




Gases, Liquids and Solids

Look at the diagrams below. Write in each box whether the labelled part is a gas, a liquid or a solid.



Answers

