



Answer Key

Measure the weight of each object.


1)

7.5 kg

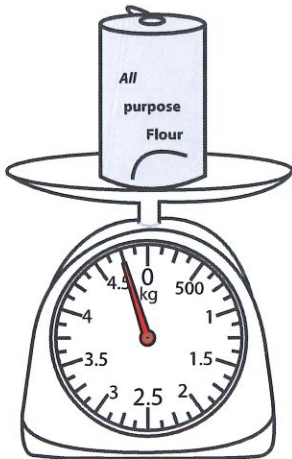
2)

100 g

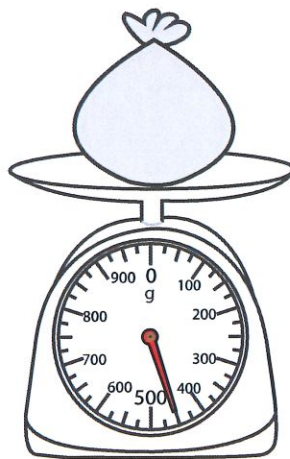
3)

1.25 kg


4)

4.75 kg


5)

450 g

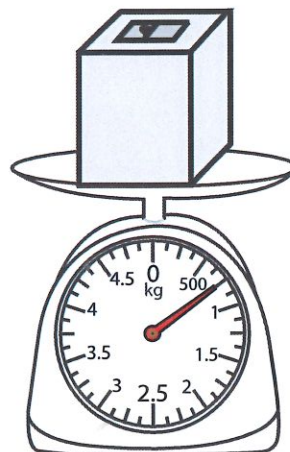
6)

150 g


7)

2.5 kg

8)

750 g

9)

700 g