Name : _____ Score : _____

Answer Key

Measure the weight of each object.

1)

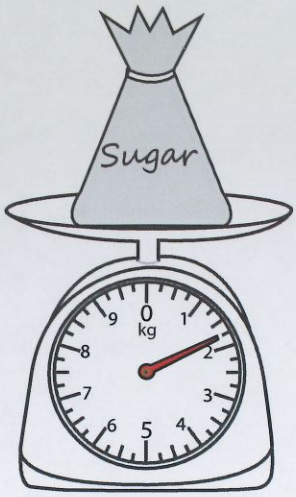

1.75 kg

2)

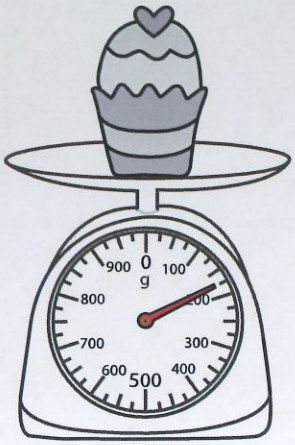

175 g

3)

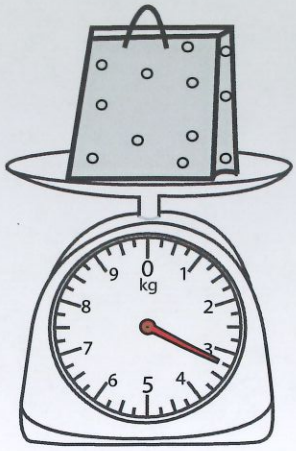

3.25 kg

4)

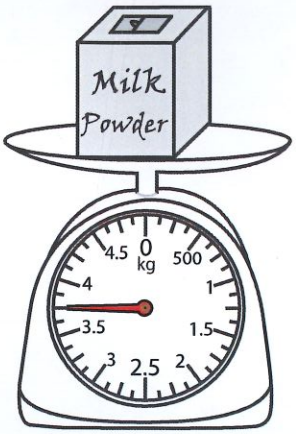

3.75 kg

5)

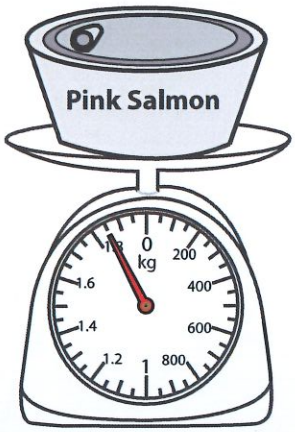

1.85 kg

6)

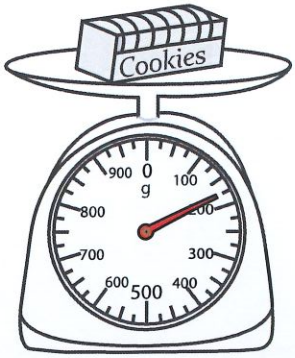

175 g

7)

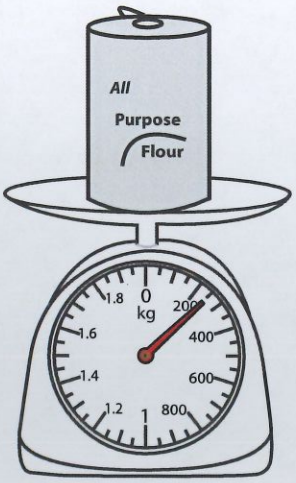

250 g

8)

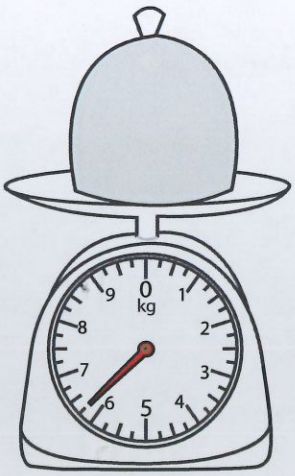

6.25 kg

9)

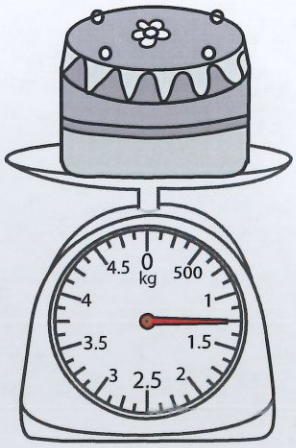

1.25 kg