Tens and Ones – Challenge 2

LO: To learn to spot how many tens and ones there are

Success criteria:

- Count how many tens there are in my cube tower
- Count how many one there are

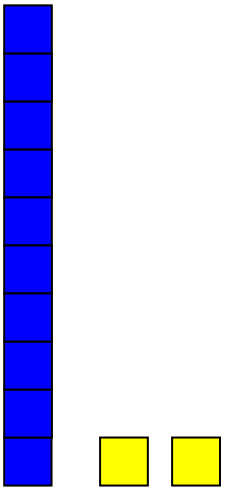

_____tens + _____ones/units =_____

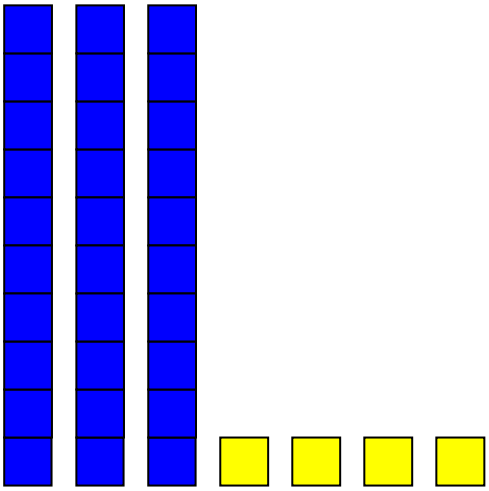

_____tens + _____ones/units =_____

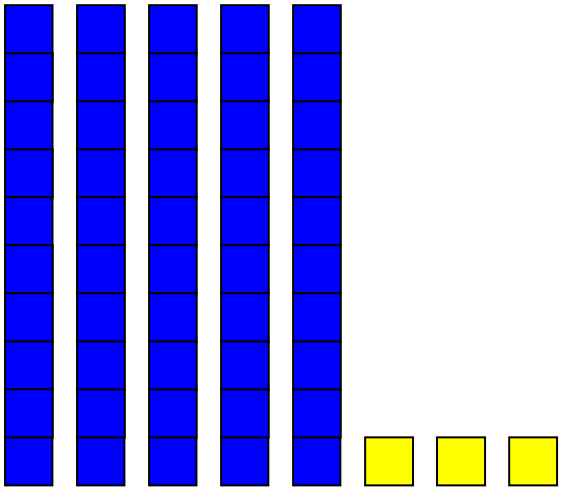

_____tens + _____ones/units =_____

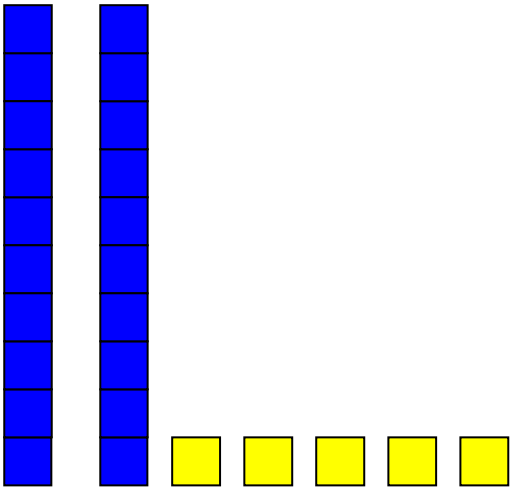

_____tens + _____ones/units =_____

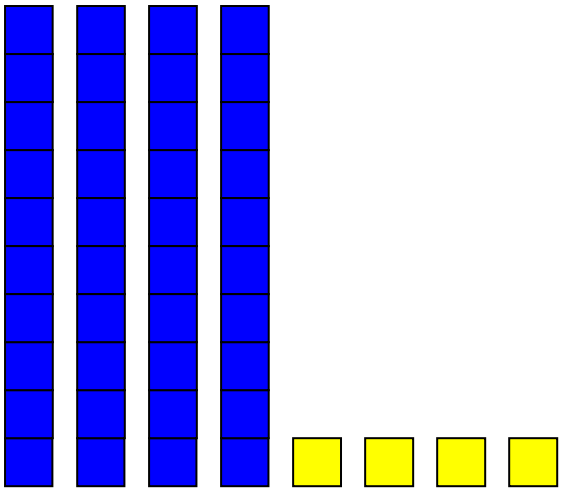

_____tens +_____ones/units =

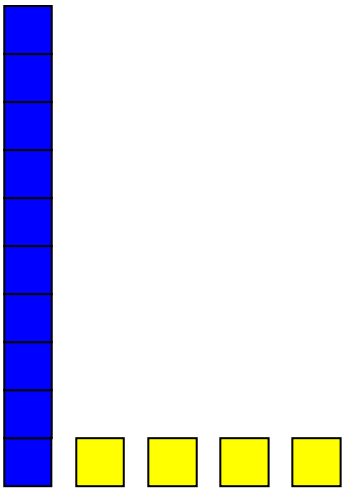

_____tens + _____ones/units =_____