

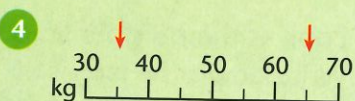
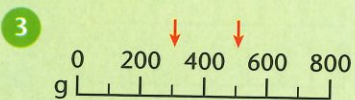
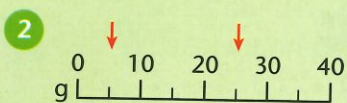









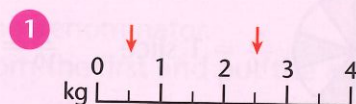
TARGET To use a range of scales to measure weight.

Work out the measurement shown by each arrow.

A



B



C

